Name: _____

Addition Facts 1-5

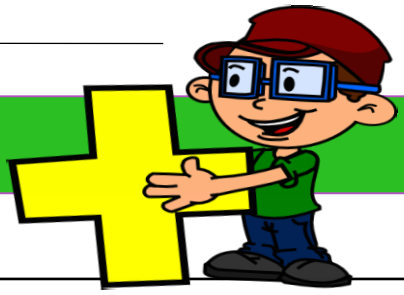

Find the Sum.

1. 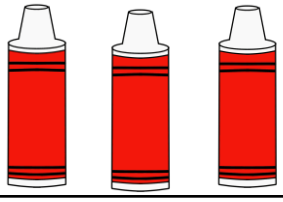 + =

2. 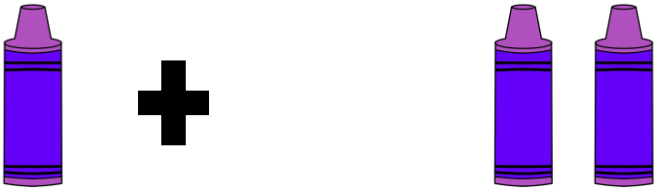 + =

3. 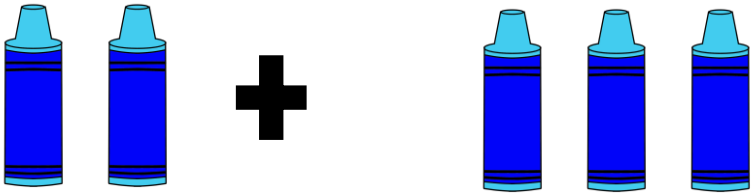 + =

4. 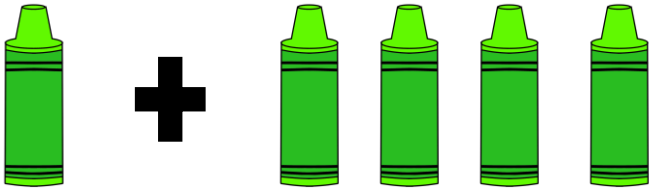 + =

5. 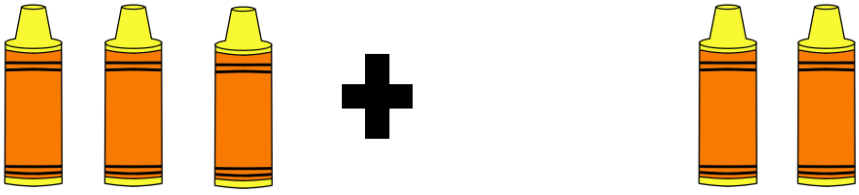 + =

6. 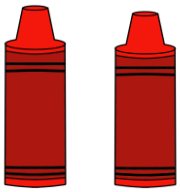 + =

7. + 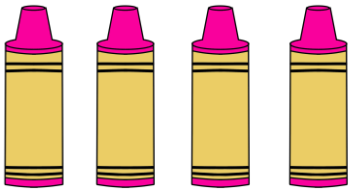 =

©2017 Nike Anderson's Classroom

Name: _____

Addition Facts 1-5

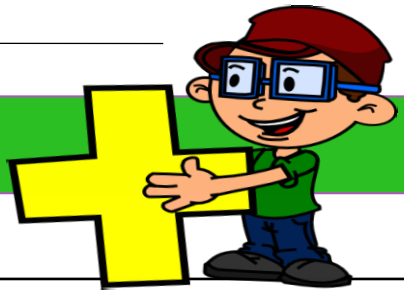

Find the Sum.

1. 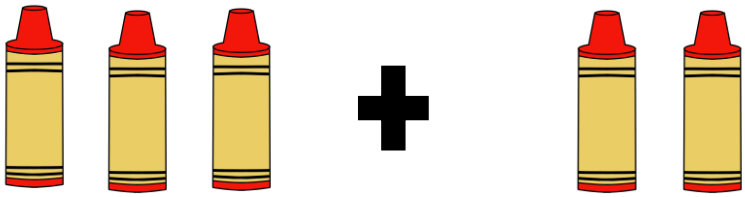

2. 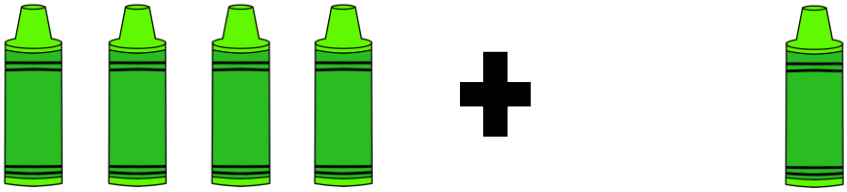

3. 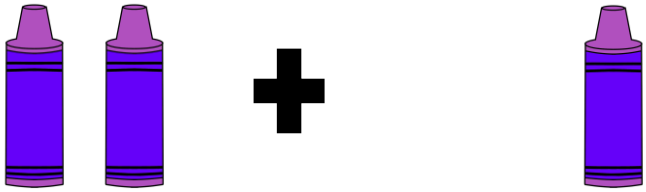

4. 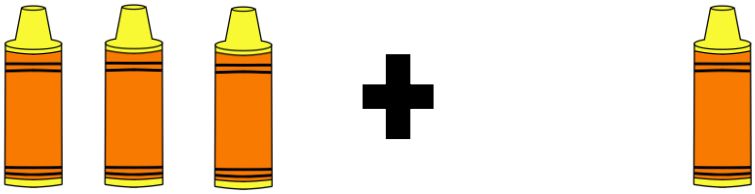

5. 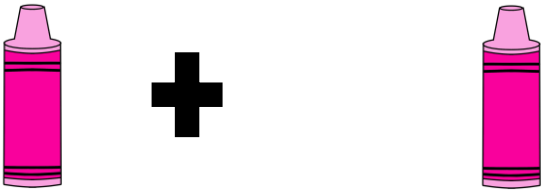

6. 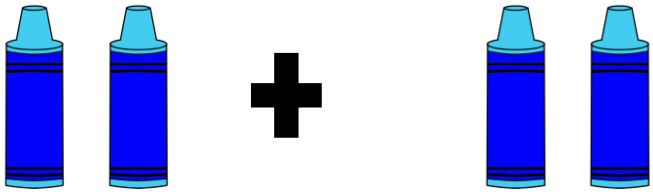

7. 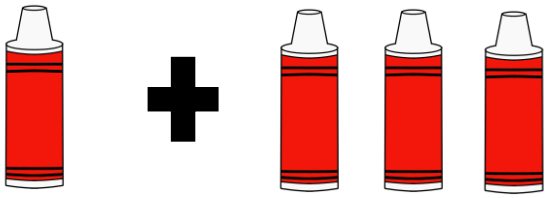

©2017 Nike Anderson's Classroom

Name: _____

Addition Facts 6-10

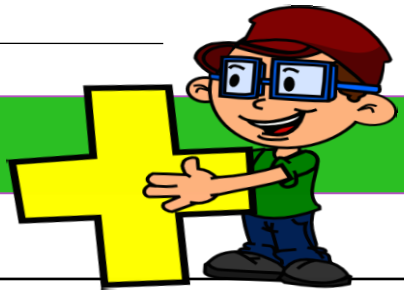

Find the Sum.

1. 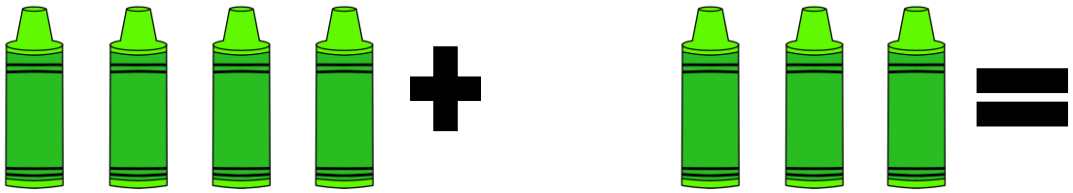

2. 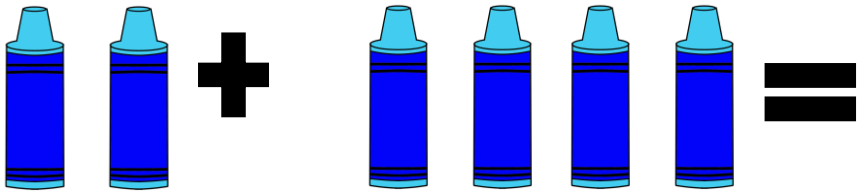

3. 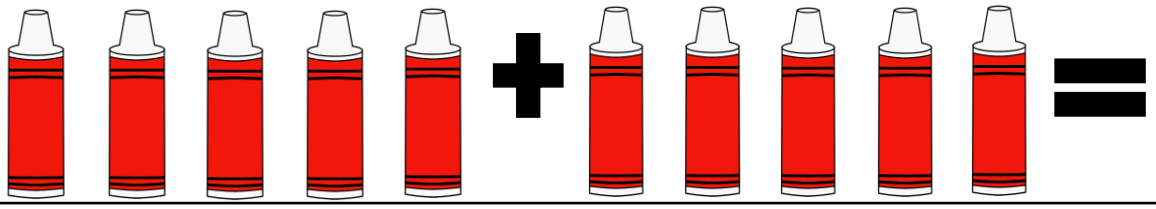

4. 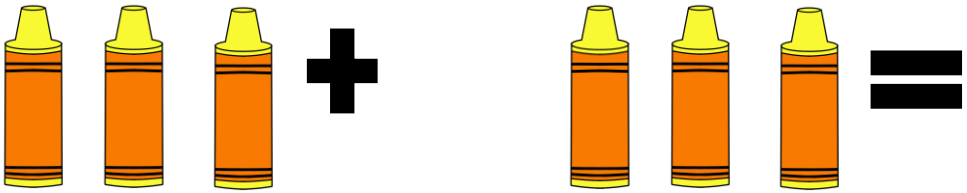

5. 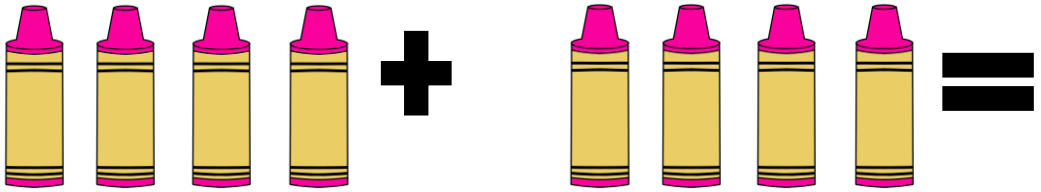

6. 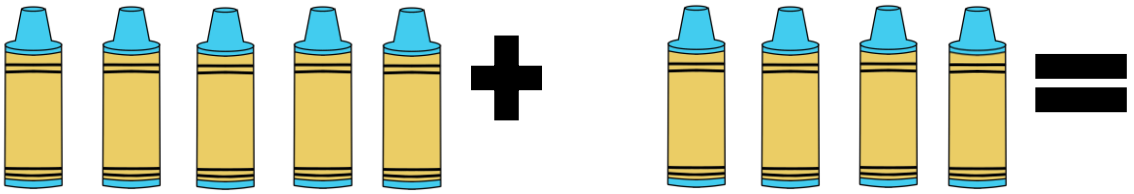

7. 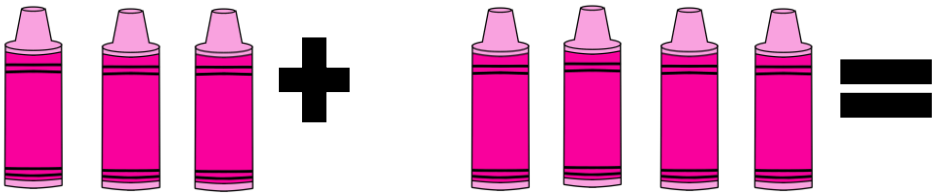

©2017 Nike Anderson's Classroom

Name: _____

Addition Facts 6-10

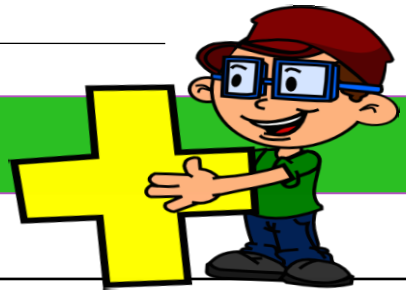

Find the Sum.

1. 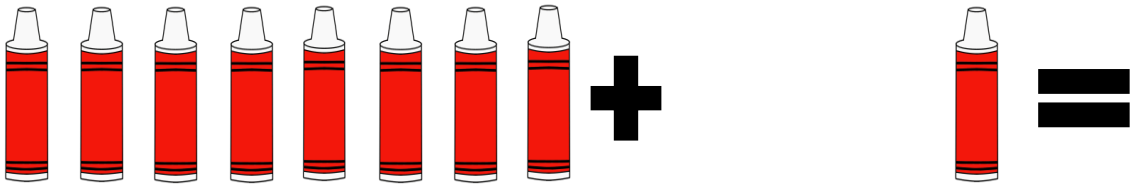

2. 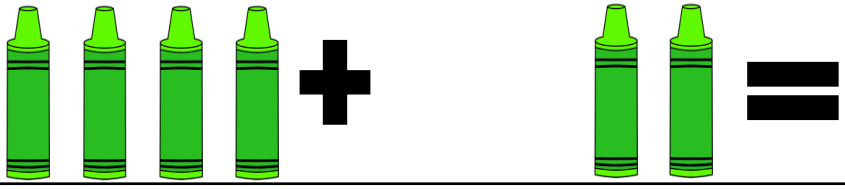

3. 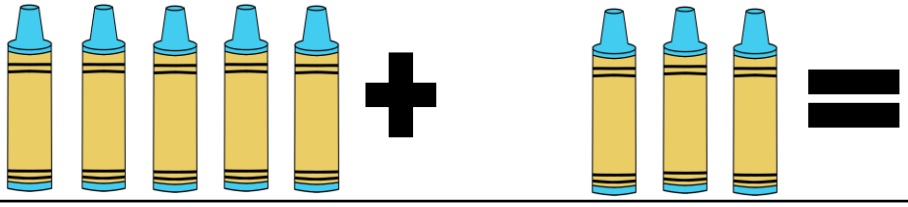

4. 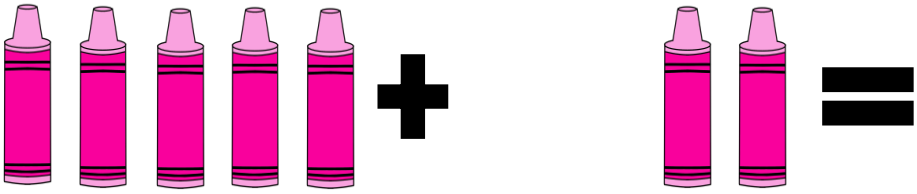

5. 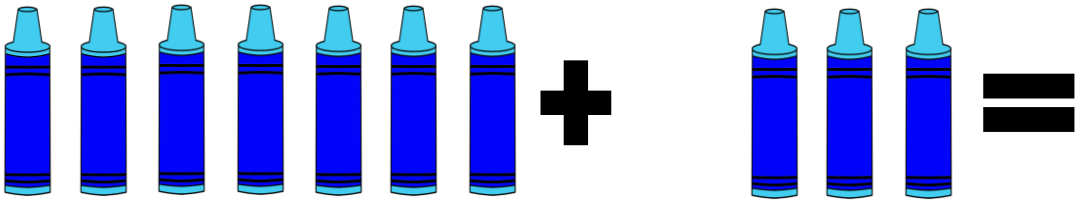

6. 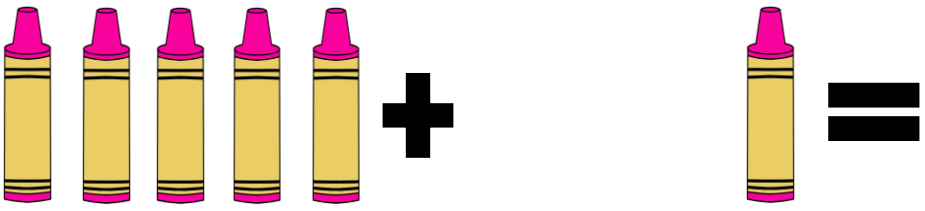

7. 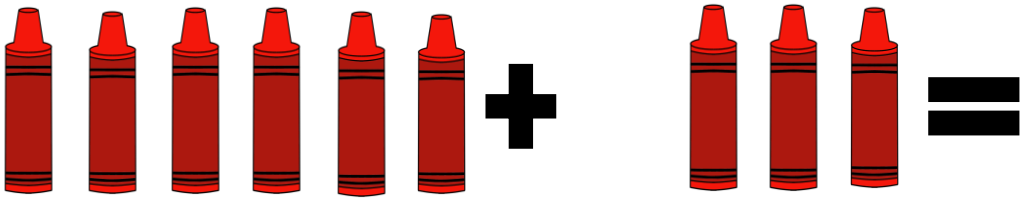

©2017 Nike Anderson's Classroom